Nome _____

Data _____

1. Conta e circunda os números correspondentes.

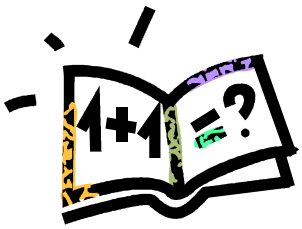

1 2 3

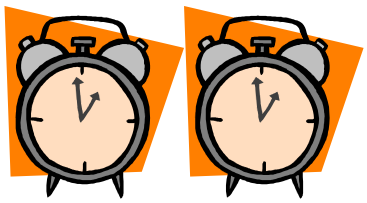

1 2 3

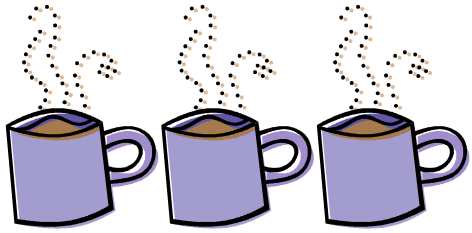

1 2 3

2.

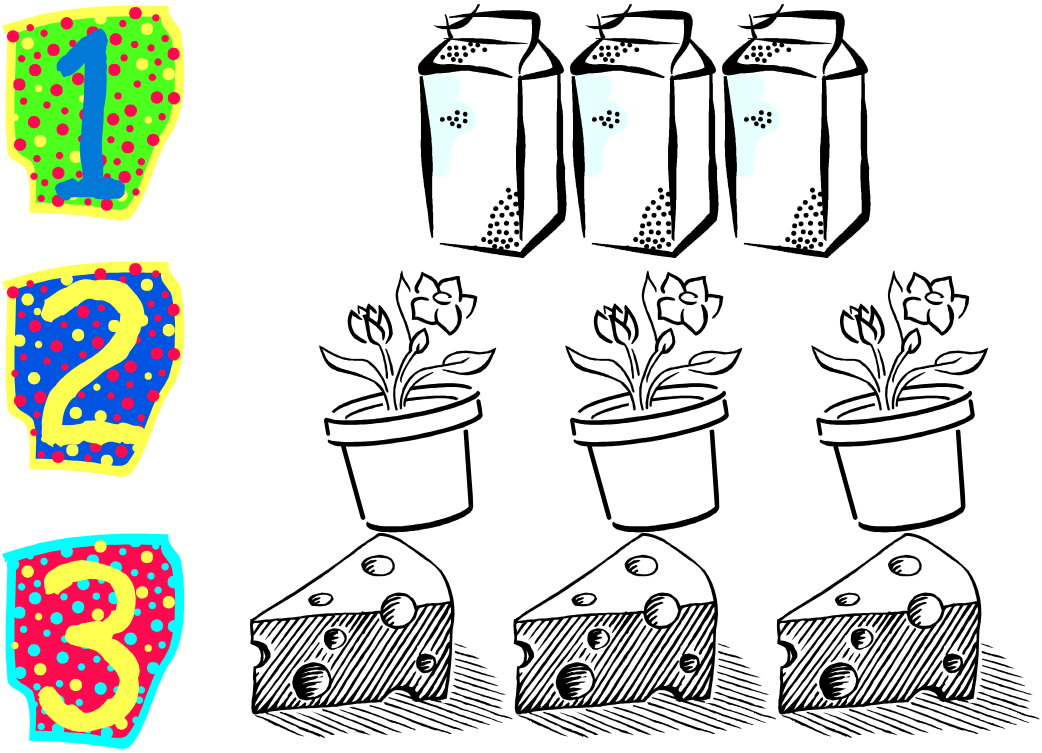

Pinta a quantidade que se indica.

3. Completa.

1 - _____ _____ _____ _____

2 - _____ _____ _____ _____

3 - _____ _____ _____ _____